Read, Write and Compare the Time: Before and After

Read the clock and work out the time before or after. Write your answer in 24-hour format.

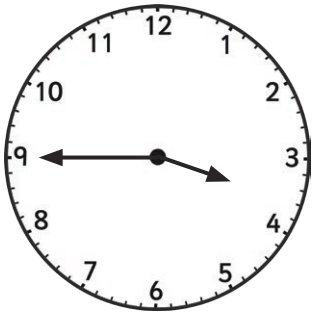

Twenty minutes after

_____

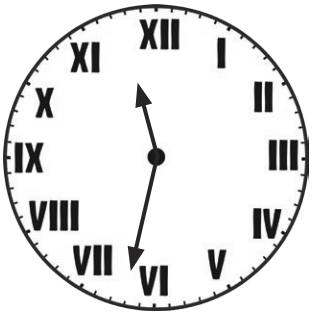

One hour and fifty minutes before

_____

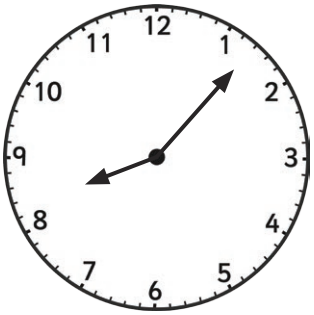

3 hours and 27 minutes after

_____

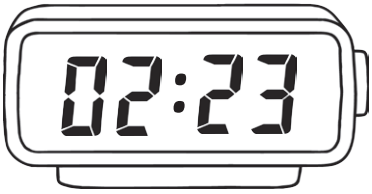

Ninety minutes before

_____

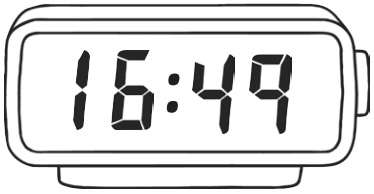

One hour and forty-two minutes after

_____

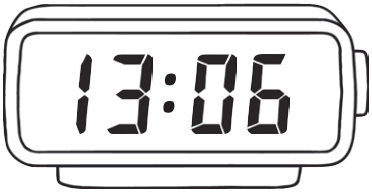

93 minutes before

_____

visit twinkl.com

Draw or write the time on the clock.

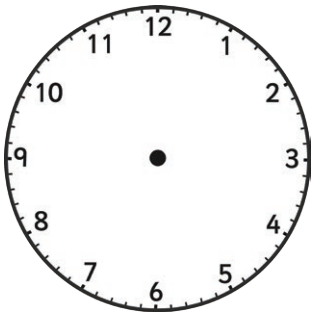

Twenty minutes after 14:52

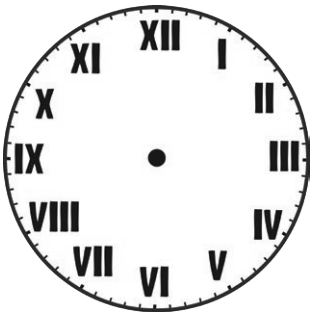

One hour and twenty minutes before 5:19 a.m.

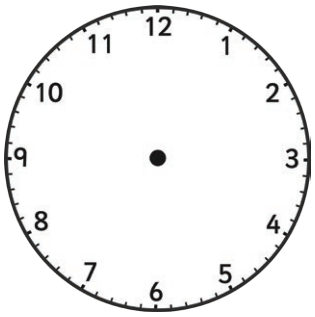

5 hours and 40 minutes after 19:44

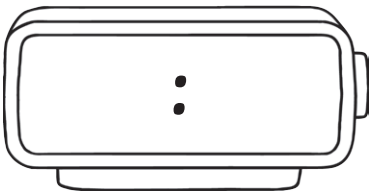

Eighty minutes before 10:15 a.m.

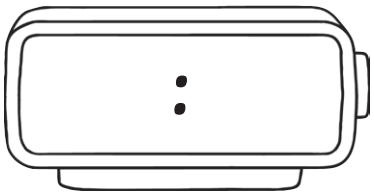

Two hours and forty-six minutes before 20:04

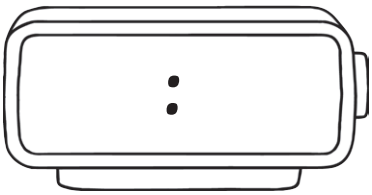

104 minutes after 22:42

visit twinkl.com

Read, Write and Compare the Time: What's the Difference?

All clocks show the time on the same day unless indicated.

Write the difference between each pair of clocks in:

a) hours and minutes

b) minutes alone

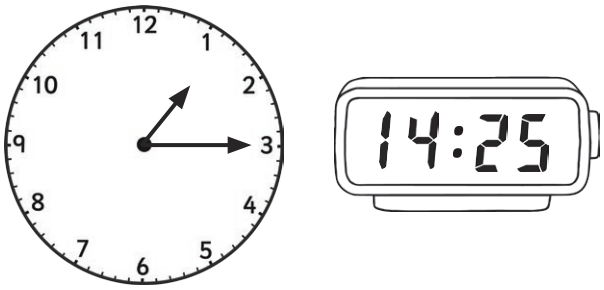

Afternoon

a) _____

b) _____

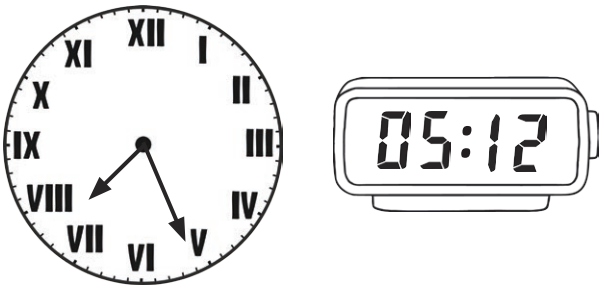

Morning

a) _____

b) _____

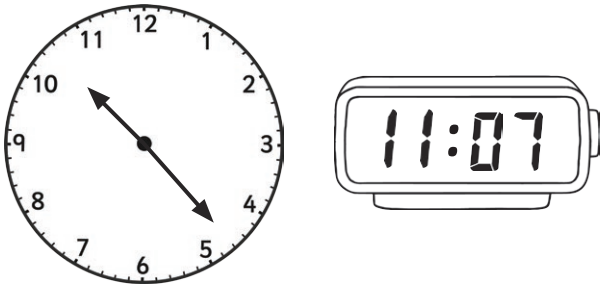

Morning

a) _____

b) _____

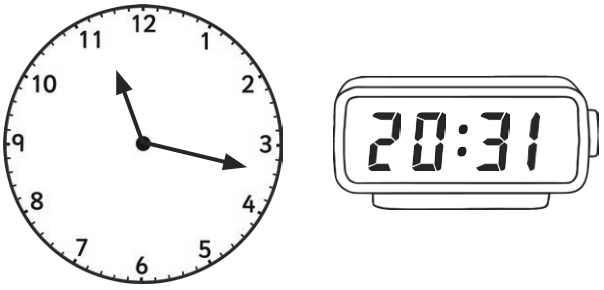

Evening

a) _____

b) _____

visit twinkl.com

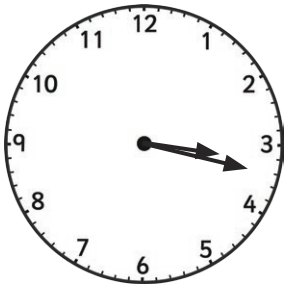

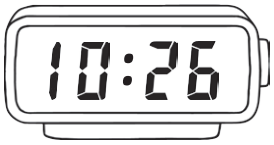

Afternoon

a) _____

b) _____

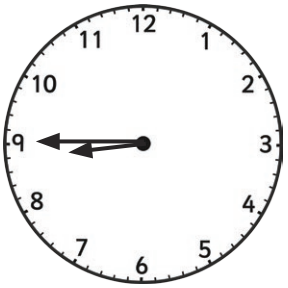

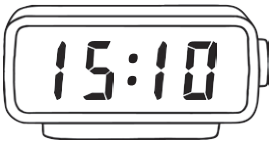

Morning

a) _____

b) _____

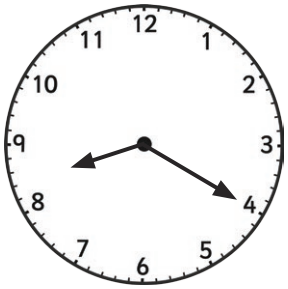

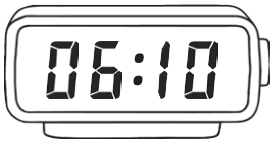

The next day

Evening

a) _____

b) _____

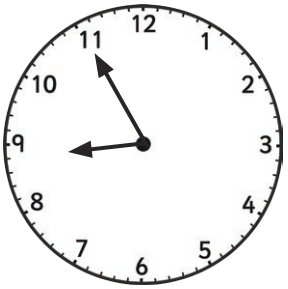

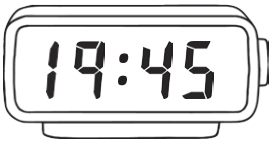

The previous day

Morning

a) _____

b) _____

visit twinkl.com

Read, Write and Compare the Time: Before and After Answers

Read the clock and work out the time before or after. Write your answer in 24-hour format.

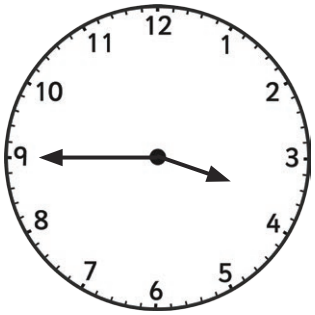

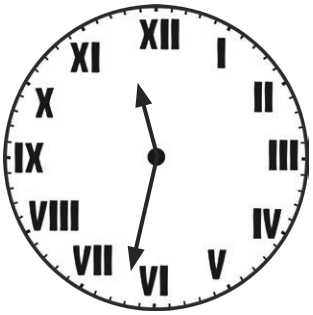

Twenty minutes after

04:05 or 16:05

One hour and fifty minutes before

09:42 or 21:42

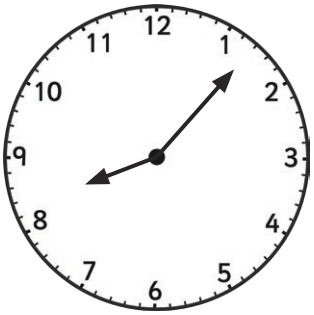

3 hours and 27 minutes after

11:34 or 23:34

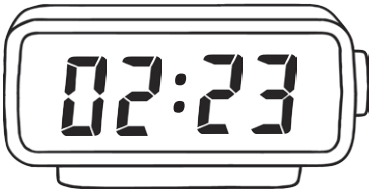

Ninety minutes before

00:53

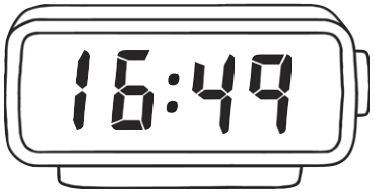

One hour and forty-two minutes after

18:31

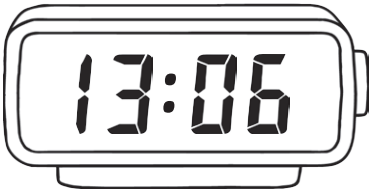

93 minutes before

11:33

Read, Write and Compare the Time: Before and After Answers

Draw or write the time on the clock.

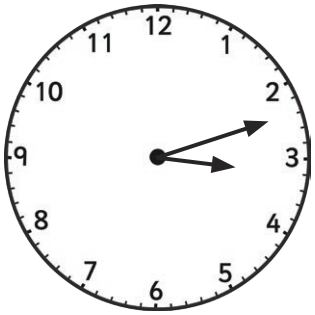

Twenty minutes after 14:52

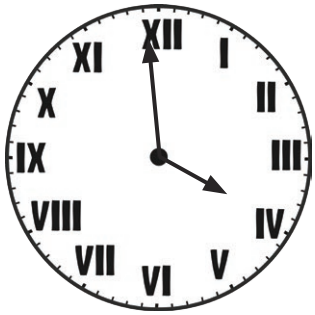

One hour and twenty minutes before 5:19 a.m.

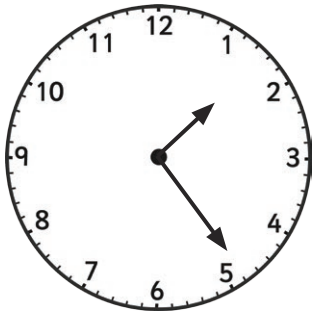

5 hours and 40 minutes after 19:44

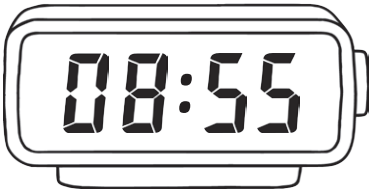

Eighty minutes before 10:15 a.m.

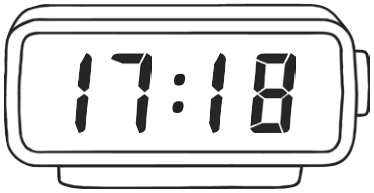

Two hours and forty-six minutes before 20:04

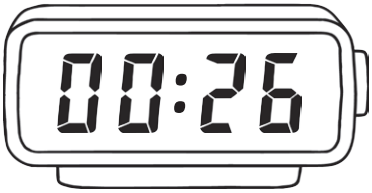

104 minutes after 22:42

Read, Write and Compare the Time: What's the Difference? Answers

All clocks show the time on the same day unless indicated.

Write the difference between each pair of clocks in:

a) hours and minutes

b) minutes alone

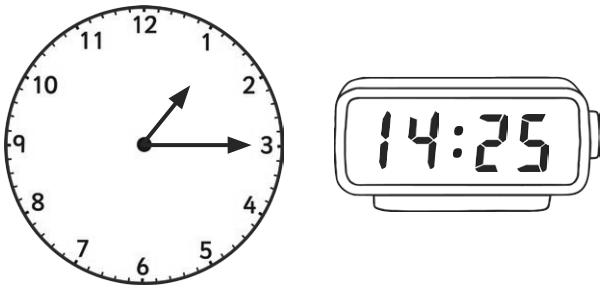

Afternoon

a) **1 hour 10 minutes**

b) **70 minutes**

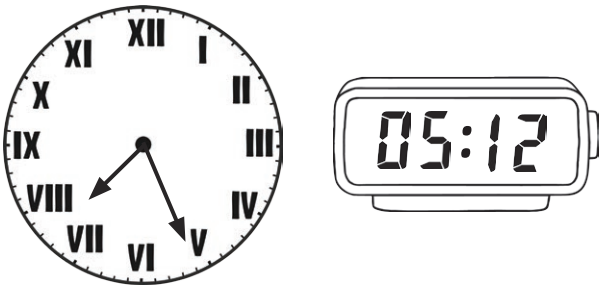

Morning

a) **2 hours 14 minutes**

b) **134 minutes**

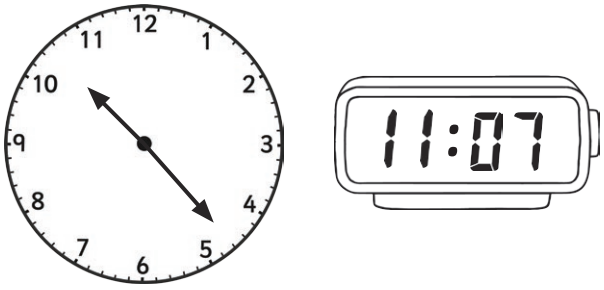

Morning

a) **44 minutes**

b) **44 minutes**

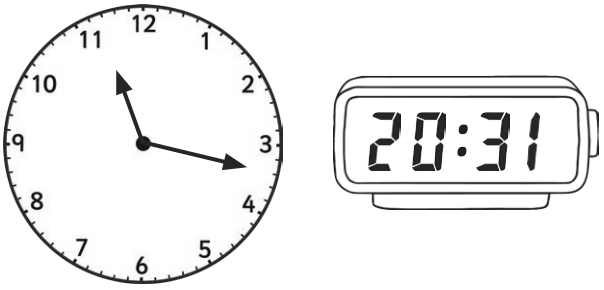

Evening

a) **2 hours 46 minutes**

b) **166 minutes**

Read, Write and Compare the Time: What's the Difference? Answers

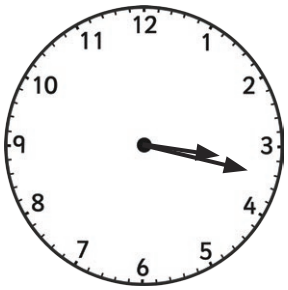

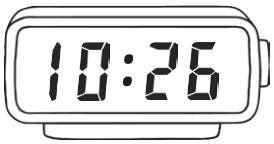

Afternoon

a) **4 hours 51 minutes**

b) **291 minutes**

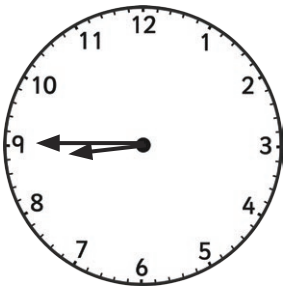

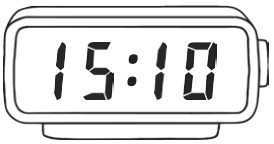

Morning

a) **6 hours 25 minutes**

b) **385 minutes**

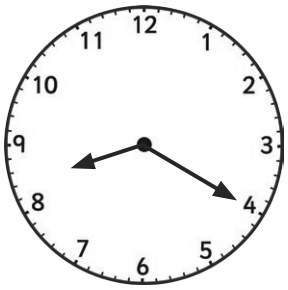

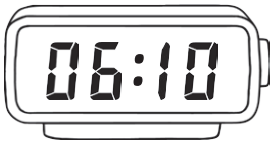

The next day

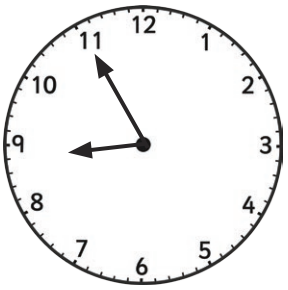

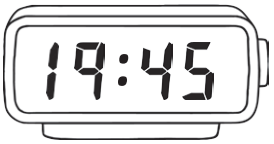

Evening

a) **9 hours 50 minutes**

b) **590 minutes**

The previous day

Morning

a) **13 hours 10 minutes**

b) **790 minutes**