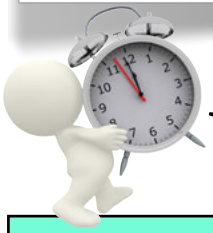

Name: _____ Date: _____

Use the North America Time Zone Map A to help you find the answers to these questions!

1.If it is 11am in London, what time is it in Washington, D.C.?

2.If it is 3pm in London, what time is it in Mexico City?

3.If it is midnight in London, what time is it in Anchorage?

4.If it is midday in London, what time is it in Edmonton?

5.If it is 9am in Dawson, what time is it in London?

6.If it is 1pm in Santo Domingo, what time is it in London?

7.If it is 4pm in Los Angeles, what time is it in Havana?

8.If it is 7am in Anchorage, what time is it in Winnipeg?

9.If it is 2pm in Dallas, what time is it in Los Angeles?

10.If it is 5am in Washington, D.C., what time is it in Denver?

11.If it is midnight in Paris, what time is it in Mexico City?

12.If it is 10am in Cairo, what time is it in Anchorage?

13.Javi lives in Havana and his sister Maria lives in London. What might Javi be doing when his sister is eating breakfast at 7am?

14.Mel lives in Anchorage and wants to call her friend in Washington, D.C. at 9pm Mel's time. Is this a good idea? Why or why not?

15.Jonah flies from Dallas to London. He leaves Dallas at 9pm. The flight takes 9 hours. What time is it in London when he gets there?

Copyright © PlanBee Resources Ltd 2014

North America

Worksheet 5B

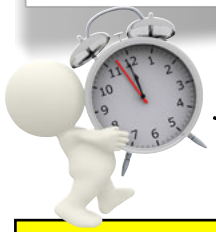

Name: _____ **Date:** _____

Use the North America Time Zone Map B and a map or atlas to help you find the answers to these questions!

1. If it is 11am in London, what time is it in Washington, D.C., USA?

2. If it is 3pm in London, what time is it in Mexico City?

3. If it is midnight in London, what time is it in Anchorage, Alaska, USA?

4. If it is midday in London, what time is it in Edmonton, Canada?

5. If it is 9am in Dawson, Canada, what time is it in London?

6. If it is 1pm in the Dominican Republic, what time is it in London?

7. If it is 4pm in Los Angeles, California, USA, what time is it in Havana, Cuba?

8. If it is 7am in Portland, Oregon, USA, what time is it in Ottawa, Canada?

9. If it is 2pm in Jamaica, what time is it in Managua, Nicaragua?

10. If it is 5am in New York, USA, what time is it in Las Vegas, Nevada, USA?

11. If it is midnight in Paris, France, what time is it in San José, Costa Rica?

12. If it is 10am in Cairo, what time is it in Vancouver, Canada?

13. Javi lives in Havana and his sister Maria lives in London. What might Javi be doing when his sister is eating breakfast at 7am?

14. Mel lives in Anchorage and wants to call her friend in Washington, D.C. at 9pm Mel's time. Is this a good idea? Why or why not?

15. Jonah flies from Dallas to London. He leaves Dallas at 9pm. The flight takes 9 hours. What time is it in London when he gets there?

Copyright © PlanBee Resources Ltd 2014

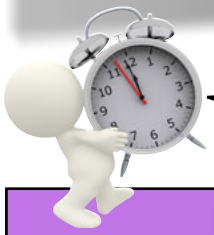

Name: _____ Date: _____

Use the World Time Zone Map and a map or atlas to help you find the answers to these questions!

Rafael lives in Mexico City, Mexico. What time is it in each of these locations if it is 10am for Rafael?

London, UK:	Cairo, Egypt:	Ottawa, Canada:
Moscow, Russia:	Beijing, China:	Las Vegas, Nevada, USA:

Ansa lives in Denver, Colorado, USA. What time is it in each of these locations if it is 10am for Ansa?

Oslo, Norway:	Edinburgh, Scotland:	Edmonton, Canada:
Tokyo, Japan:	Sydney, Australia:	Kingston, Jamaica:

Eddie lives in Anchorage, Alaska. What time is it in each of these locations if it is 1pm for Eddie?

Cardiff, Wales:	Johannesburg, South Africa:	Managua, Nicaragua:
Astana, Kazakhstan:	Washington, D.C., USA:	Kuala Lumpur, Malaysia:

Copyright © PlanBee Resources Ltd 2014

North America Time Zone Map A

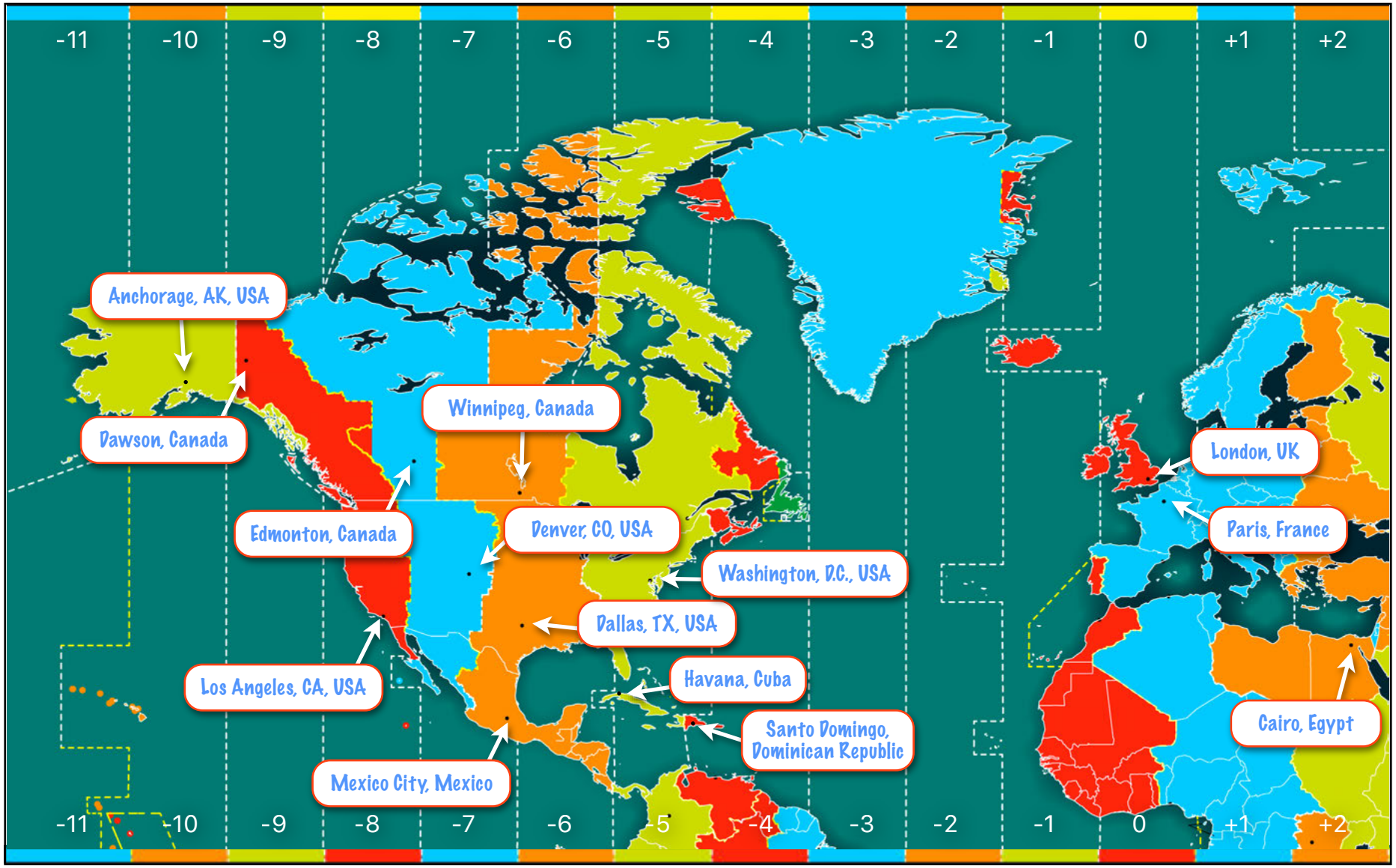

Copyright © PlanBee Resources Ltd 2014

North America Time Zone Map B

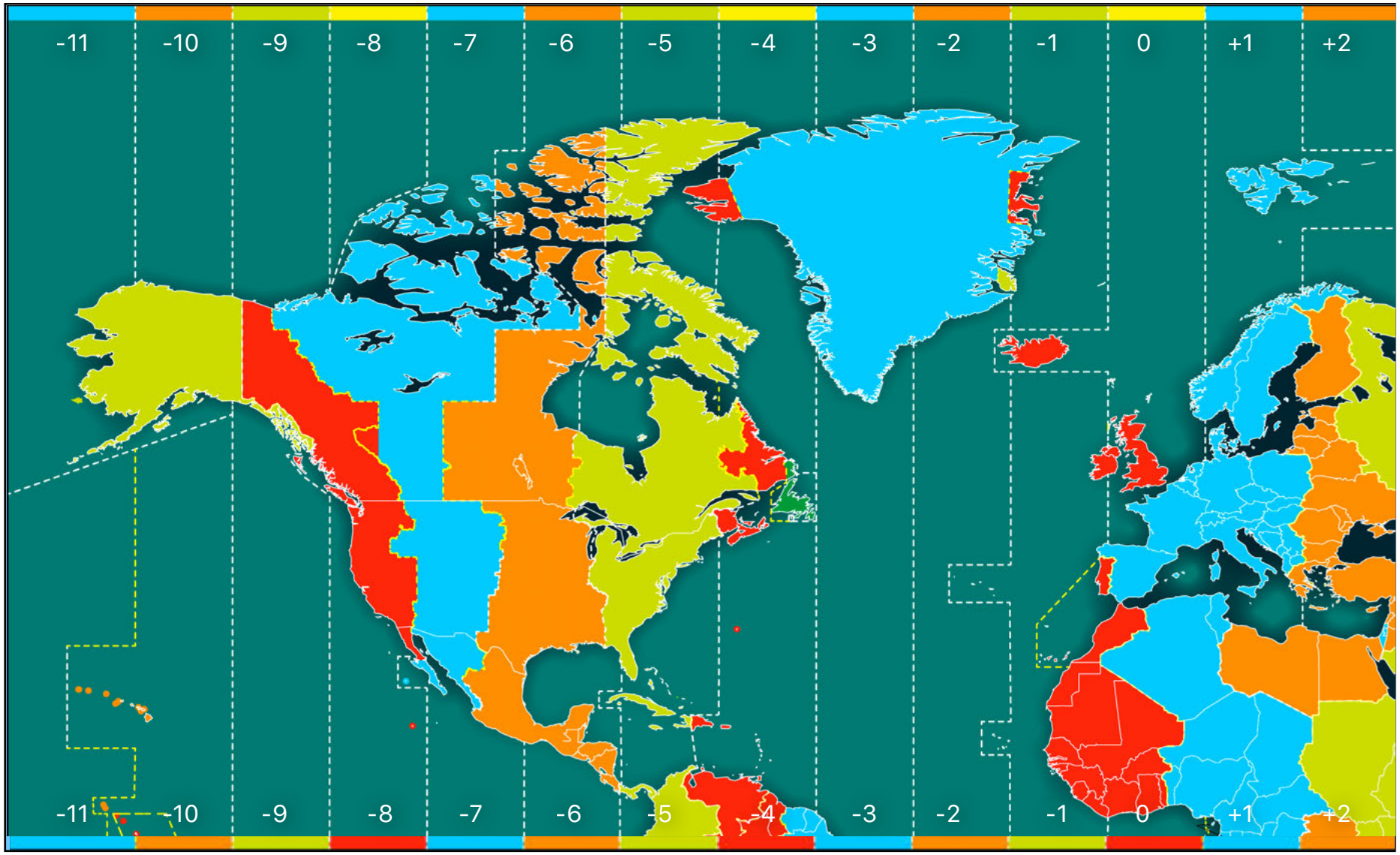

Copyright © PlanBee Resources Ltd 2014

North America

World Time Zone Map

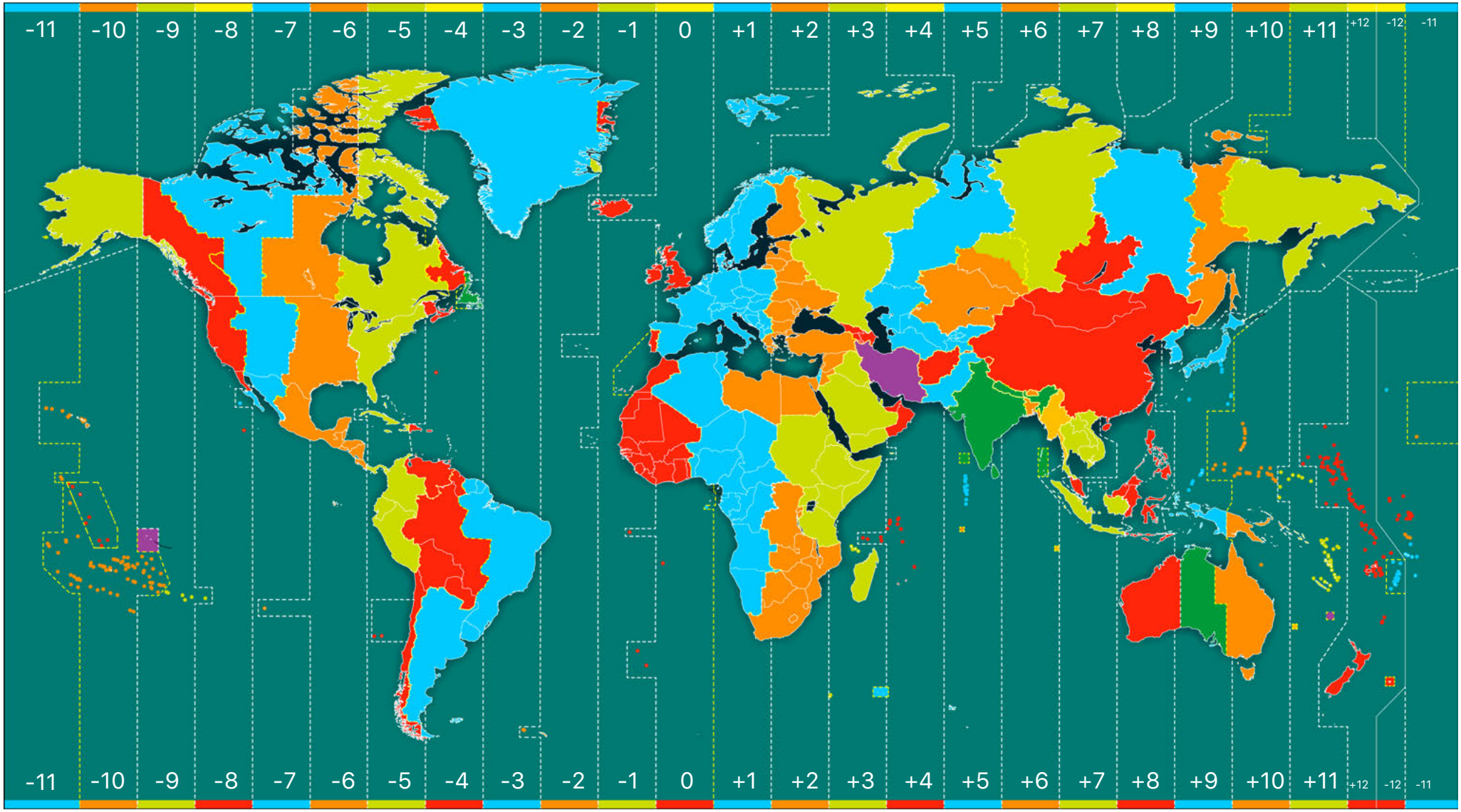

Copyright © PlanBee Resources Ltd 2014

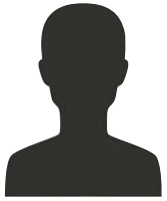

Name:
Andrés

Location: Havana, Cuba

Occupation: Construction worker

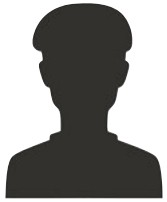

Name:
Claude

Location: Ottawa, Canada

Occupation: Journalist

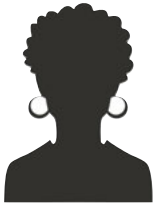

Name:
Gloria

Location: Kingston, Jamaica

Occupation: Office worker

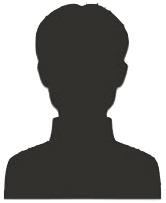

Name:
Jeremy

Location: Louisiana, USA

Occupation: Teacher

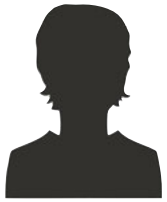

Name:
Spencer

Location: Alaska, USA

Occupation: Fisherman

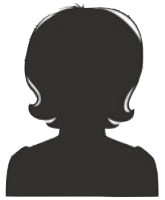

Name:
Kacey

Location: California, USA

Occupation: Cinema worker

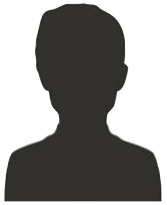

Name:
Frankie

Location: Vancouver, Canada

Occupation: Primary school student

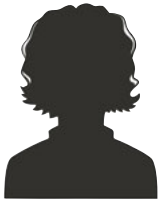

Name:
Maritza

Location: San Salvador, El Salvador

Occupation: Shop worker

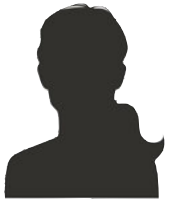

Name:
Jennifer

Location: New York, USA

Occupation: Teacher

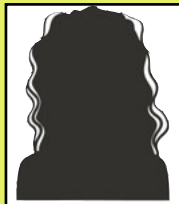

Name:
Carina

Location: Colorado, USA

Occupation: Primary school student

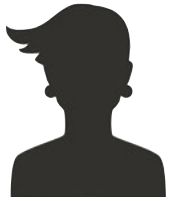

Name:
Estella

Location: San José, Costa Rica

Occupation: Banker

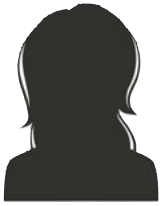

Name:
Juana

Location: Mexico City, Mexico

Occupation: Office worker

Copyright © PlanBee Resources Ltd 2014

00:00 GMT	01:00 GMT	02:00 GMT	03:00 GMT	04:00 GMT	05:00 GMT
06:00 GMT	07:00 GMT	08:00 GMT	09:00 GMT	10:00 GMT	11:00 GMT
12:00 GMT	13:00 GMT	14:00 GMT	15:00 GMT	16:00 GMT	17:00 GMT
18:00 GMT	19:00 GMT	20:00 GMT	21:00 GMT	22:00 GMT	23:00 GMT

Copyright © PlanBee Resources Ltd 2014

Midnight GMT	1am GMT	2am GMT	3am GMT	4am GMT	5am GMT
6am GMT	7am GMT	8am GMT	9am GMT	10am GMT	11am GMT
Midday GMT	1pm GMT	2pm GMT	3pm GMT	4pm GMT	5pm GMT
6pm GMT	7pm GMT	8pm GMT	9pm GMT	10pm GMT	11pm GMT

Copyright © PlanBee Resources Ltd 2014

North America

ANSWERS Worksheet 5A

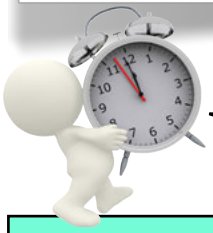

Use the North America Time Zone Map A to help you find the answers to these questions!

1.If it is 11am in London, what time is it in Washington, D.C.?

6AM

2.If it is 3pm in London, what time is it in Mexico City?

8AM

3.If it is midnight in London, what time is it in Anchorage?

2PM

4.If it is midday in London, what time is it in Edmonton?

5AM

5.If it is 9am in Dawson, what time is it in London?

5PM

6.If it is 1pm in Santo Domingo, what time is it in London?

5PM

7.If it is 4pm in Los Angeles, what time is it in Havana?

7PM

8.If it is 7am in Anchorage, what time is it in Winnipeg?

10AM

9.If it is 2pm in Dallas, what time is it in Los Angeles?

MIDDAY

10.If it is 5am in Washington, D.C., what time is it in Denver?

3AM

11.If it is midnight in Paris, what time is it in Mexico City?

5PM

12.If it is 10am in Cairo, what time is it in Anchorage?

10PM

13.Javi lives in Havana and his sister Maria lives in London. What might Javi be doing when his sister is eating breakfast at 7am?

SLEEPING

14.Mel lives in Anchorage and wants to call her friend in Washington, D.C. at 9pm Mel's time. Is this a good idea? Why or why not?

THIS IS A GOOD IDEA AS IT WILL BE 5PM IN WASHINGTON, D.C. AT MEL'S TIME

15.Jonah flies from Dallas to London. He leaves Dallas at 9pm. The flight takes 9 hours. What time is it in London when he gets there?

MIDDAY

Copyright © PlanBee Resources Ltd 2014

North America

ANSWERS Worksheet 5B

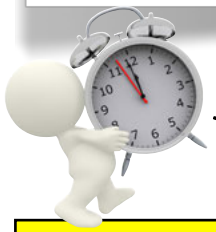

Use the North America Time Zone Map B and a map or atlas to help you find the answers to these questions!

1.If it is 11am in London, what time is it in Washington, D.C., USA?

6AM

2.If it is 3pm in London, what time is it in Mexico City?

9AM

3.If it is midnight in London, what time is it in Anchorage, Alaska, USA?

3PM

4.If it is midday in London, what time is it in Edmonton, Canada?

5AM

5.If it is 9am in Dawson, Canada, what time is it in London?

5PM

6.If it is 1pm in the Dominican Republic, what time is it in London?

5PM

7.If it is 4pm in Los Angeles, California, USA, what time is it in Havana, Cuba?

7PM

8.If it is 7am in Portland, Oregon, USA, what time is it in Ottawa, Canada?

10AM

9.If it is 2pm in Jamaica, what time is it in Managua, Nicaragua?

1PM

10.If it is 5am in New York, USA, what time is it in Las Vegas, Nevada, USA?

2AM

11.If it is midnight in Paris, France, what time is it in San José, Costa Rica?

5PM

12.If it is 10am in Cairo, what time is it in Vancouver, Canada?

MIDNIGHT

13.Javi lives in Havana and his sister Maria lives in London. What might Javi be doing when his sister is eating breakfast at 7am?

SLEEPING

14.Mel lives in Anchorage and wants to call her friend in Washington, D.C. at 9pm Mel's time. Is this a good idea? Why or why not?

THIS IS A GOOD IDEA AS IT WILL BE 5PM IN WASHINGTON, D.C. AT MEL'S TIME

15.Jonah flies from Dallas to London. He leaves Dallas at 9pm. The flight takes 9 hours. What time is it in London when he gets there?

MIDDAY

Copyright © PlanBee Resources Ltd 2014

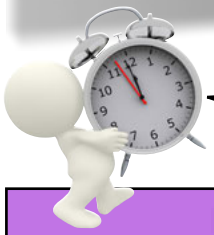

Use the World Time Zone Map and a map or atlas to help you find the answers to these questions!

Rafael lives in Mexico City, Mexico. What time is it in each of these locations if it is 10am for Rafael?

London, UK: **4PM**	Cairo, Egypt: **6PM**	Ottawa, Canada: **11AM**
Moscow, Russia: **7PM**	Beijing, China: **MIDNIGHT**	Las Vegas, Nevada, USA: **8AM**

Ansa lives in Denver, Colorado, USA. What time is it in each of these locations if it is 10am for Ansa?

Oslo, Norway: **6PM**	Edinburgh, Scotland: **5PM**	Edmonton, Canada: **10AM**
Tokyo, Japan: **2AM**	Sydney, Australia: **3AM**	Kingston, Jamaica: **11AM**

Eddie lives in Anchorage, Alaska. What time is it in each of these locations if it is 1pm for Eddie?

Cardiff, Wales: **10PM**	Johannesburg, South Africa: **MIDNIGHT**	Managua, Nicaragua: **4PM**
Astana, Kazakhstan: **4AM**	Washington, D.C., USA: **5PM**	Kuala Lumpur, Malaysia: **6AM**

Copyright © PlanBee Resources Ltd 2014